Engaging with Data Visualizations

Air Temperatures

Engaging with Data Visualizations - Air Temperatures from Different Locations Activity

Procedure

1. Interpret the air temperature data plots to determine where they are from in the world.
2. Answer the questions on each handout.

Data Graph

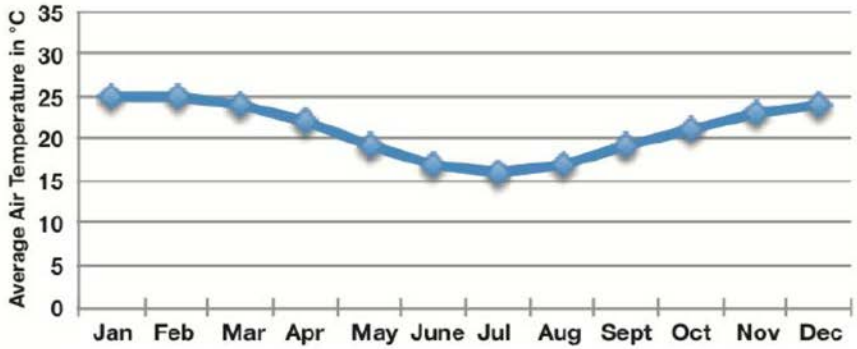

Air Temperature (°C) Over Time for Location Y

Location Y is _____

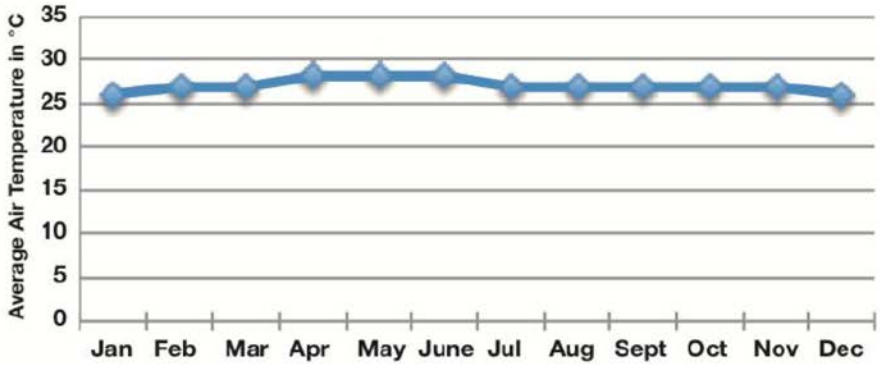

Air Temperature (°C) Over Time for Location Z

Location Z is _____

Earth is Heated Unevenly

- The sun heats Earth unevenly.
- Places near Earth's equator are generally warmer than the poles.
- Places near Earth's equator change less in temperature from winter to summer than places near the poles do.
- When it's summer north of the equator, it's winter south of the equator. When it's winter in the north, it's summer in the south.

Where were the air temperatures collected?

- In your small group, read the procedure and review graphs
- Complete each handout before moving onto the next, work on them in this order:
  - Handout A: Orientation
  - Handout B: Interpretation
  - Handout C: Synthesis
- Be ready to share your conclusions with the whole class.

Quick Write

- What skills did you need to be successful with during each step (orientation, interpretation, synthesis) of the activity?
- Which questions were the easiest/most difficult to answer? Why?
- What kinds of things helped you to solve the mystery?